Downloaded From :http://cbseportal.com/

B.Des./GDPD

DAT Prelims Sample Test Paper

Part II

Downloaded From :http://cbseportal.com/ Courtesy : NID

Downloaded From : http://cbseportal.com/

Questions 23 to 26 are of subjective type. Do not write your name anywhere in the booklet. This will lead to disqualification.

Q23.

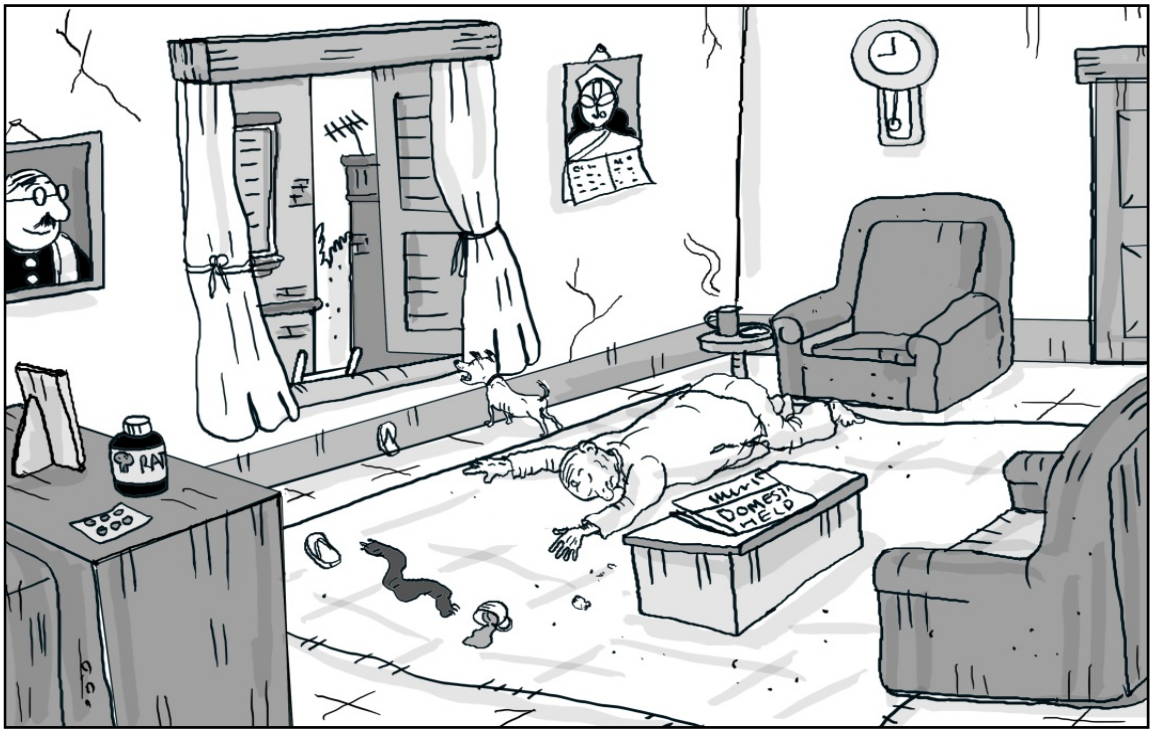

Observe the image of the scene as given below. A person tries to enter the room by a ladder from outside the window and sees the scene inside the room. Visualise and draw the scene from the person's point of view. No colour to be used. (15 marks)

Point of view

Downloaded From : http://cbseportal.com/ Courtesy : NID

Downloaded From : http://cbseportal.com/

Q24. Imagine and draw a real life situation which represents *"All that is gold does not glitter"* in a meaningful way. Use the space given to draw and explain your interpretation in 5 lines.
No colour to be used.

(20 marks)

Downloaded From : http://cbseportal.com/ Courtesy : NID

Downloaded From : http://cbseportal.com/

Q23.

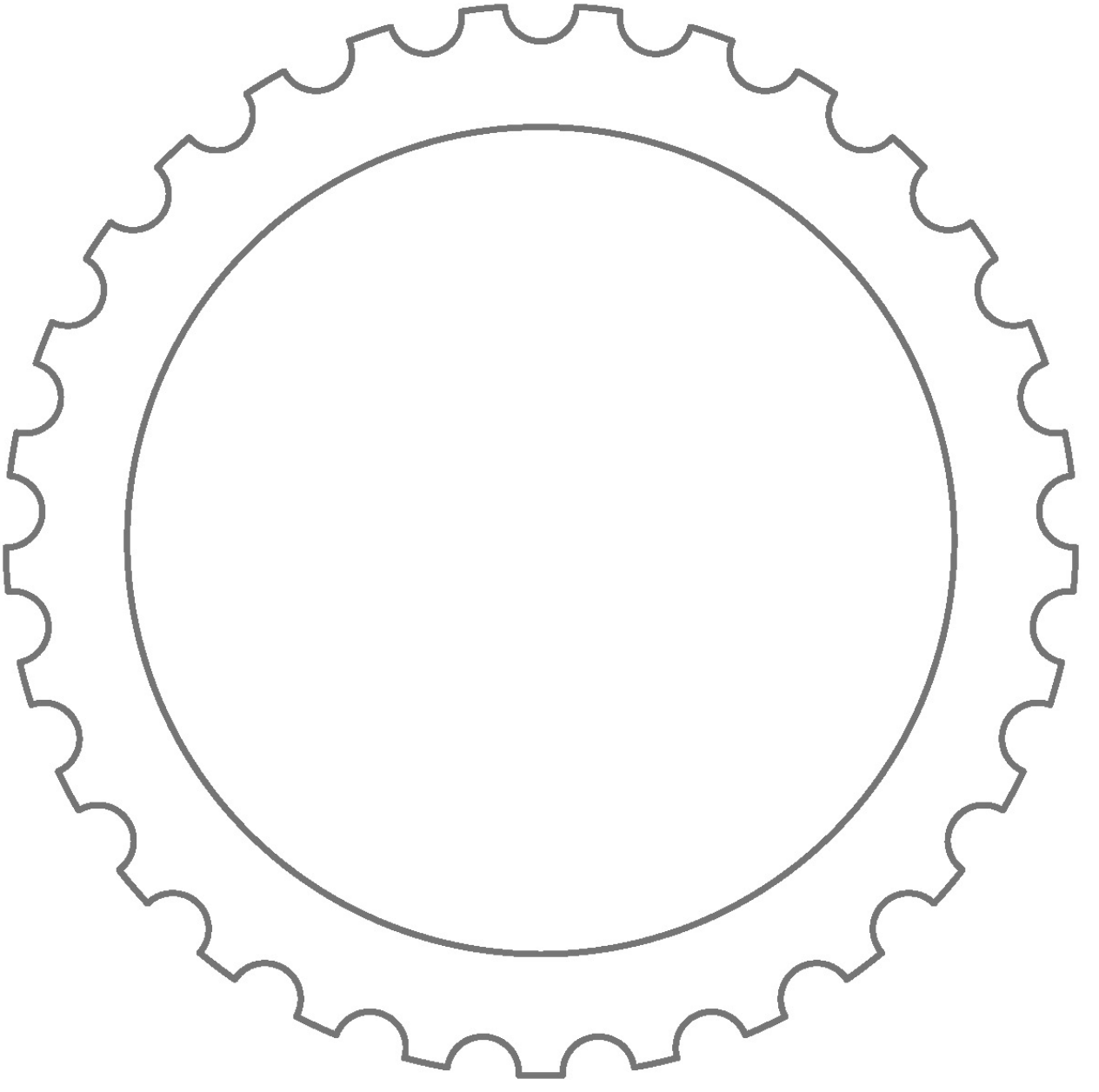

To commemorate the 150th birth anniversary of Mahatma Gandhi, the Government of India has invited ideas to design a CIRCULAR postage stamp (Rs.20) from young minds. Depict your idea for the stamp in the given format. (you need to use colours). (15 marks)

Downloaded From : http://cbseportal.com/ Courtesy : NID

Downloaded From : http://cbseportal.com/

Q26. Visualise & draw the following as instructed. Do not use colour.

A Draw a person sitting at a dining table with a plate, stainless steel spoon and fork laid out in front of him/her. (8 marks)

Downloaded From : http://cbseportal.com/ Courtesy : NID

Downloaded From : http://cbseportal.com/

B. An ant is sitting on the tip of a spoon handle. Draw the view of the table from the point of view of an ant. (6 marks)

C. Visualise and draw a stainless steel spoon and fork tied into a knot at their handles. (6 marks)

Downloaded From : http://cbseportal.com/ Courtesy : NID

Downloaded From : http://cbseportal.com/

Space for Rough Work

Downloaded From : http://cbseportal.com/ Courtesy : NID